Assignment-8 Class – I Subject: Maths Teacher Name: Mrs. Paramjeet Kaur

Name _____ Class & Sec _____Roll No: _____Date: _____

Q1)

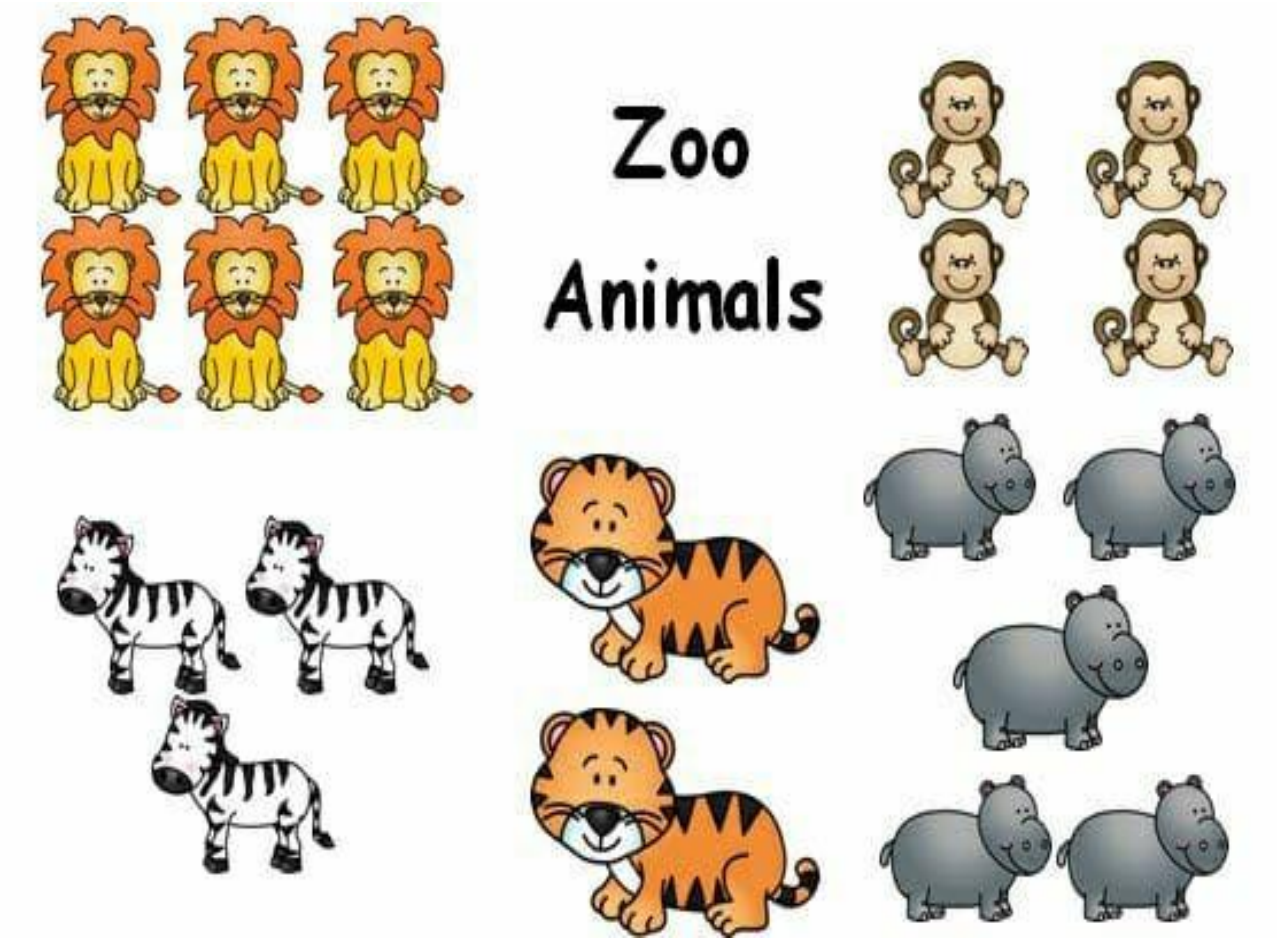

Look at the picture and write how many animals are there.

Animals	Animals Number
Tigers	
Lions	
Monkeys	
Hippos	
Zebras	

1. **The animal that is most in number _____**

2. **The animal that is least in number _____**

Q2

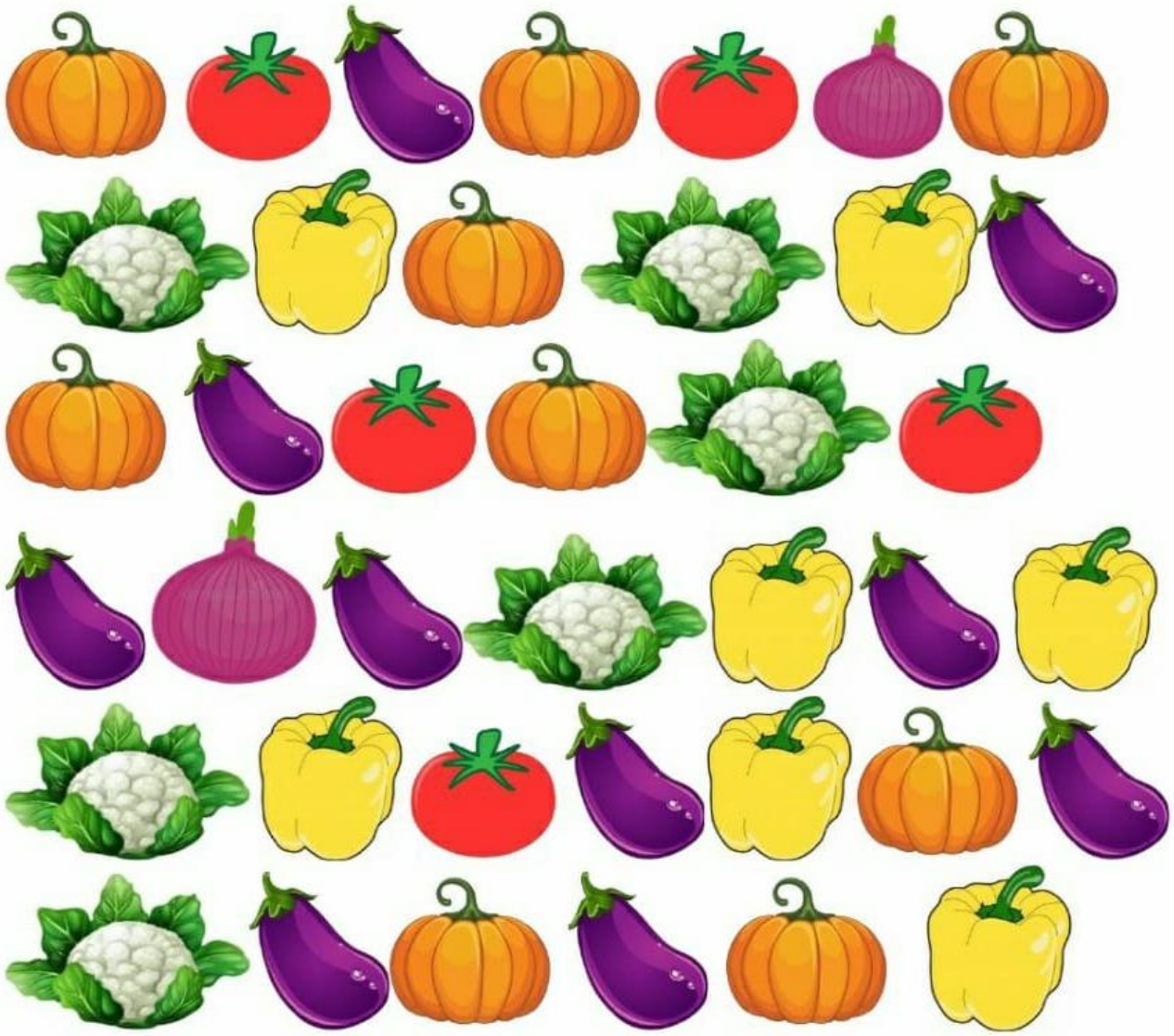

A vegetable seller has the following vegetables in his cart. Help him by counting the vegetables. Write the number correctly in the list.

Q1. Count the vegetables and write the correct number in the list below.

brinjal	
pumpkin	
tomato	
cauliflower	
Bell pepper	
onion	

a) Which vegetable is most in number? _____

b) How many pumpkins and bell peppers are there in all? _____

c) Which vegetable is least in number? ___

d) How many vegetables are there in all? ___

Q3

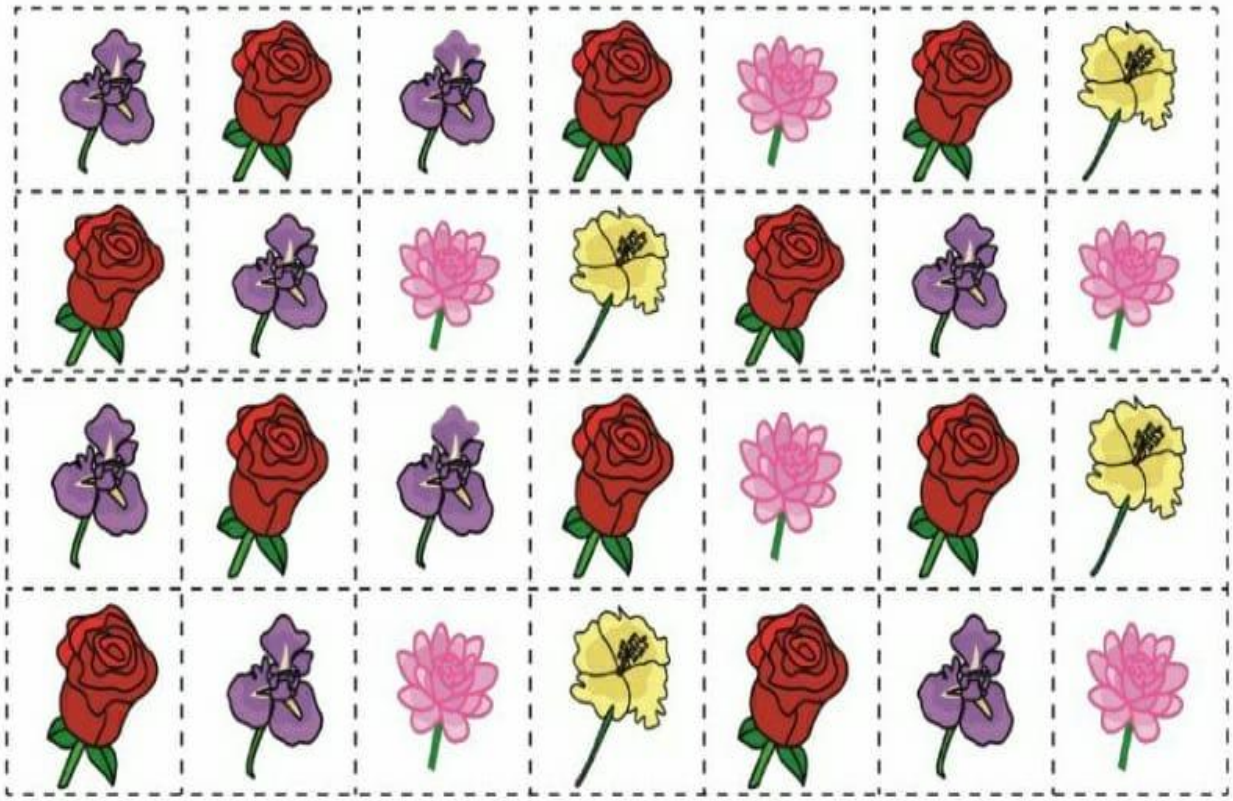

Count the flowers – rose, lotus, jasmine & orchid & Write the number correctly in the list.

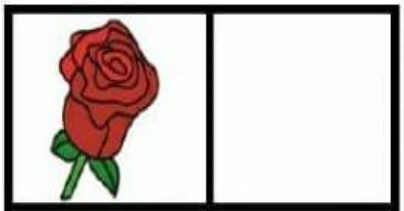	
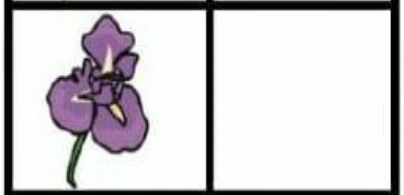	
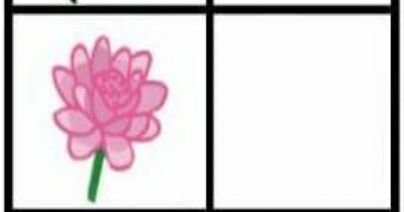	
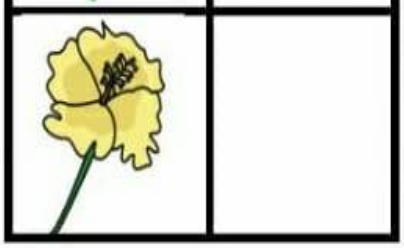	

Look at the list and answer the following.

1.Which flower is the most in number?

_____

2. Which flower is the least in number?

_____

3. How many flowers are there in all?

_____

4. How many types of flowers are there?

_____